Surface Area Formulas
You can use these on the test.

Surface Area of a Cylinder

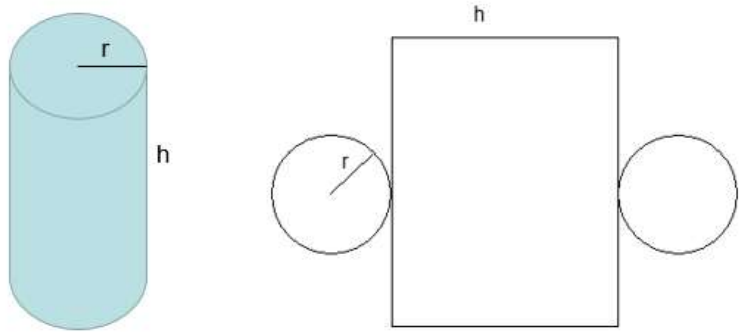

$$S = 2\pi r^2 + 2\pi rh$$

Surface Area of a Cone

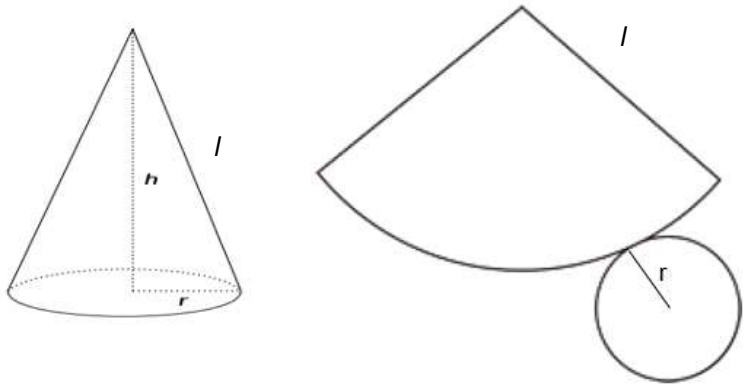

$$S = \pi r^2 + \pi rl$$

Surface Area of a Sphere

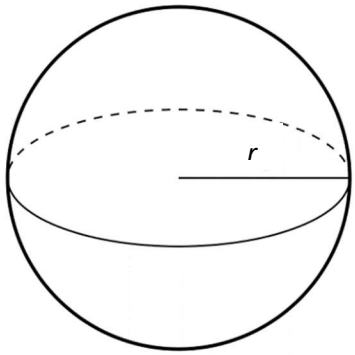

$$S = 4\pi r^2$$

Surface Area Formulas
You can use these on the test.